A to Z WORKSHEET

Time Worksheet (Class 2)

Name: .....

Class: .....

Download App

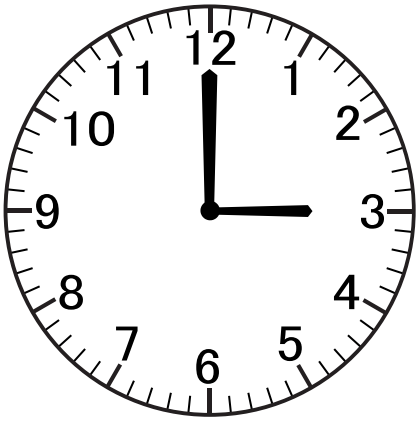

Instruction : Write the time shown on the analog clocks:

:

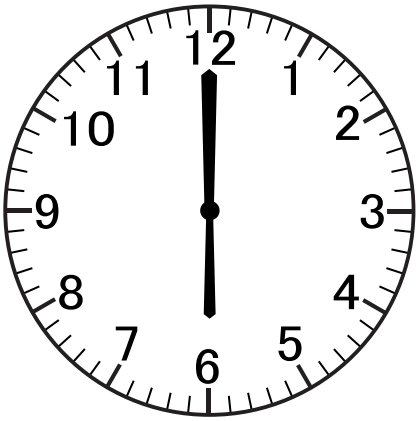

:

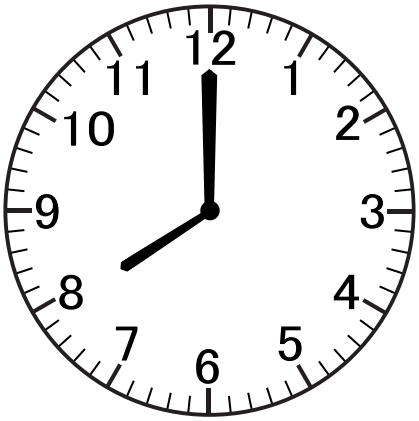

:

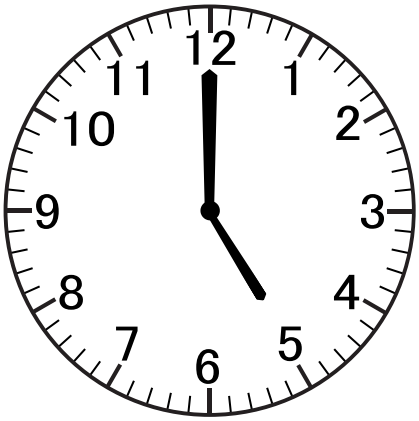

:

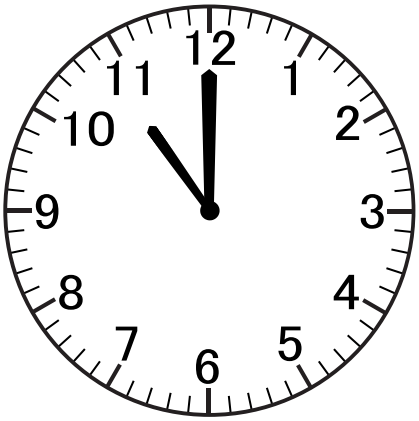

:

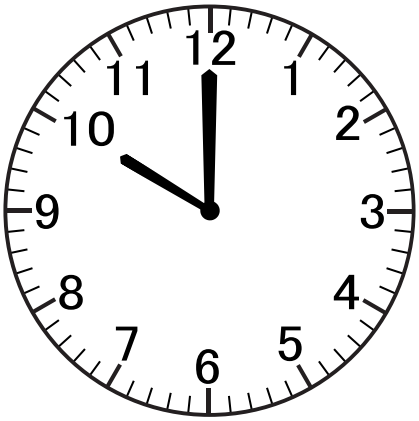

:

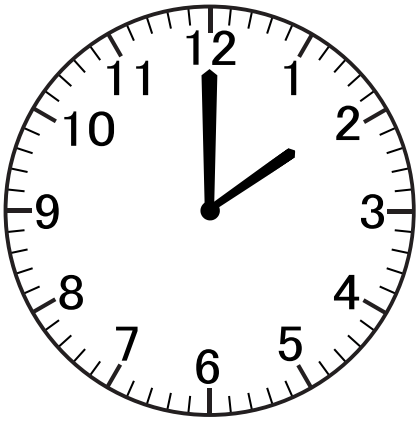

:

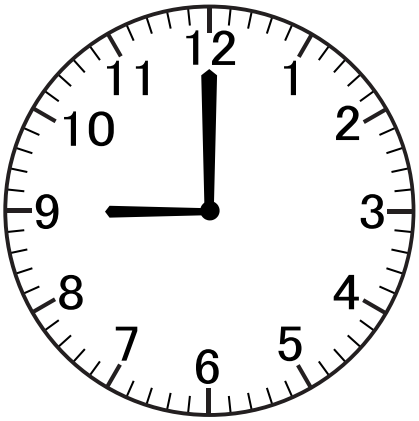

:

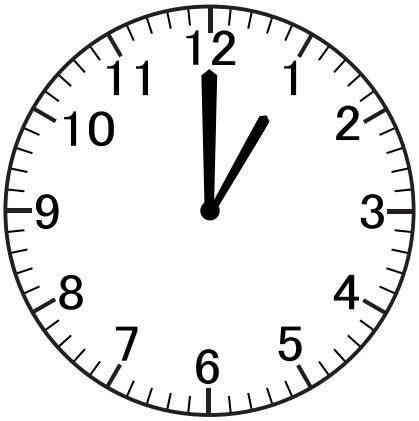

:

A to Z WORKSHEET

Time Worksheet (Class 2)

Name: .....

Class: .....

Download App

Instruction : Write the time on the clocks below:

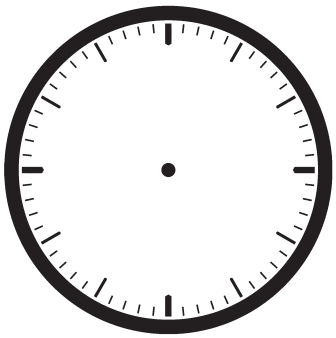

3:00

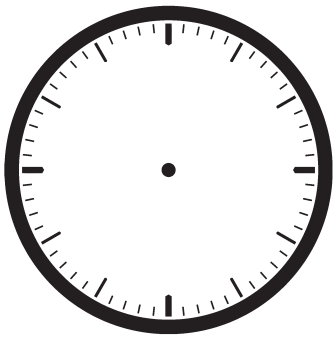

4:00

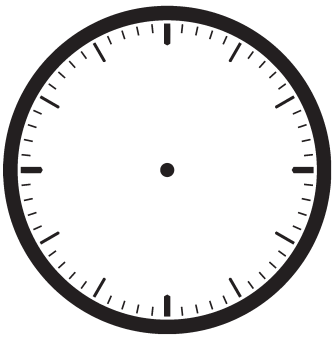

9:00

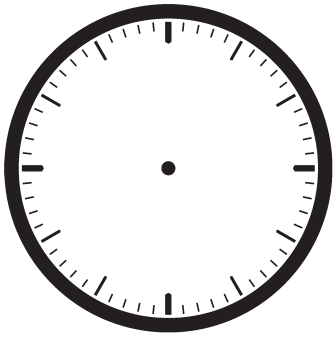

12:00

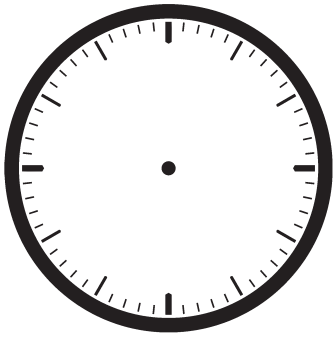

6:00

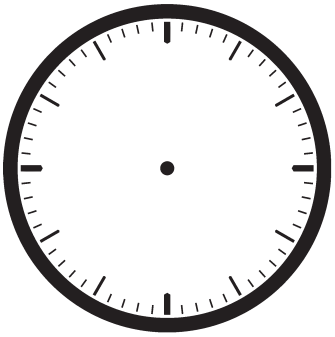

11:00

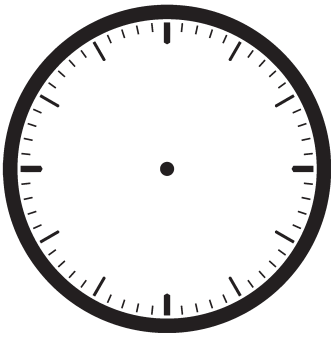

7:00

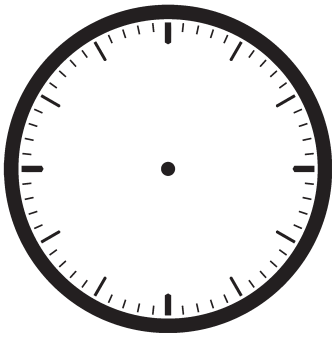

1:00

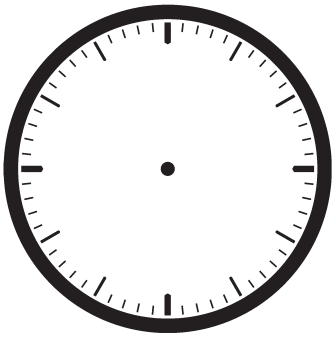

2:00

What time is it?

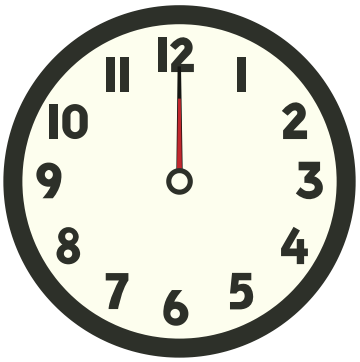

Instruction : Look at each clock. Encircle the time each shows.

12:00
6:00
12:30

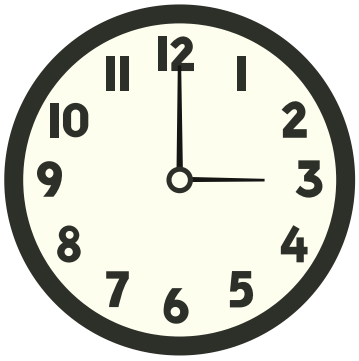

8:00
3:00
12:30

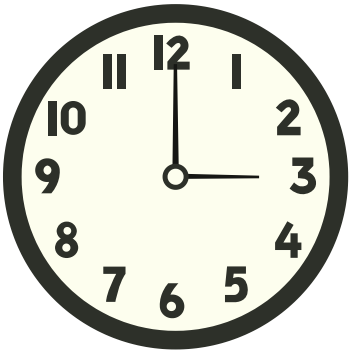

12:00
6:00
3:00

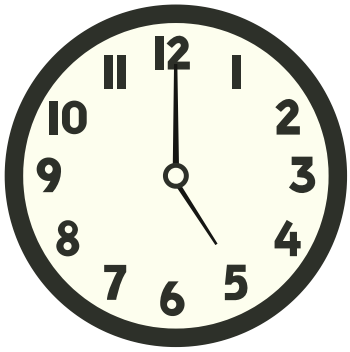

5:00
12:00
1:30

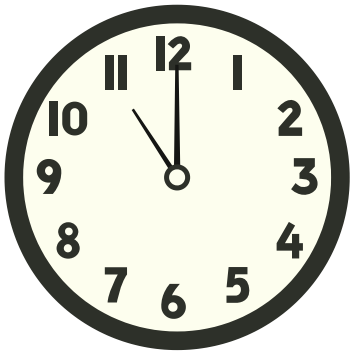

12:00
11:00
1:30

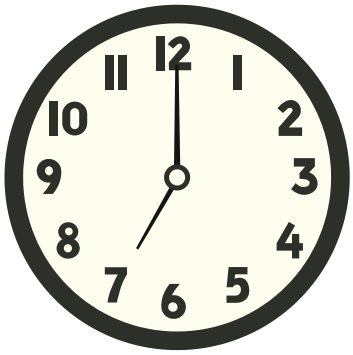

12:00
7:00
1:30