Count and Match Worksheets

Name:

Class:

Match the correct number to their numerals.

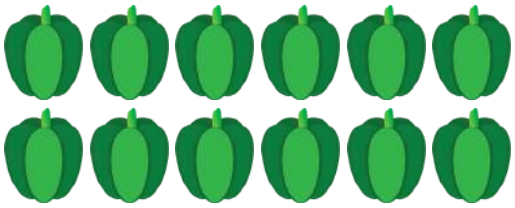

15

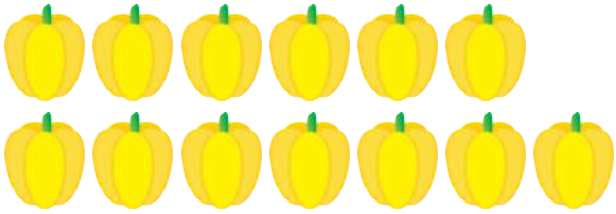

13

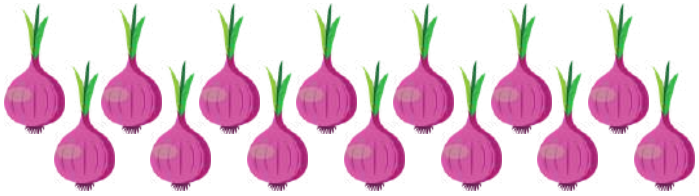

17

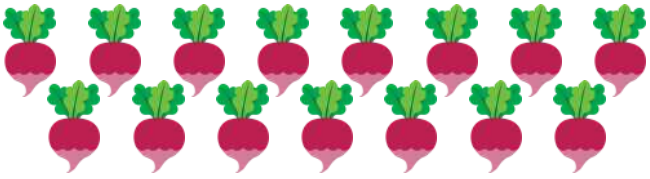

12

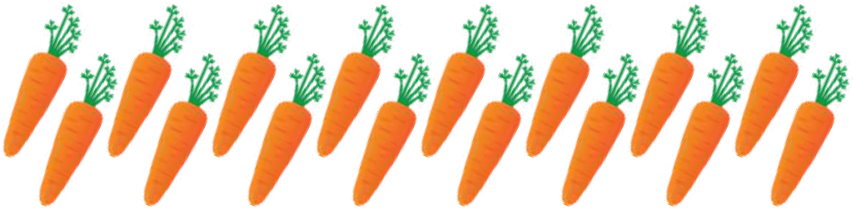

14

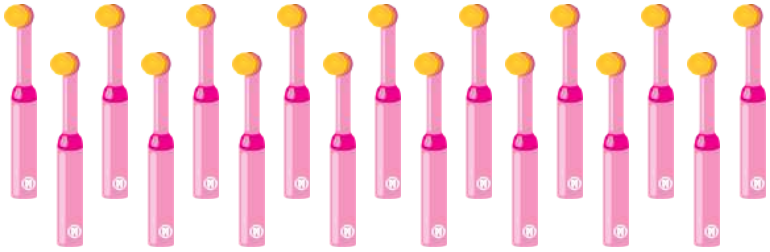

16

Count and Match Worksheets

Name:

Class:

Match the correct number to their numerals.

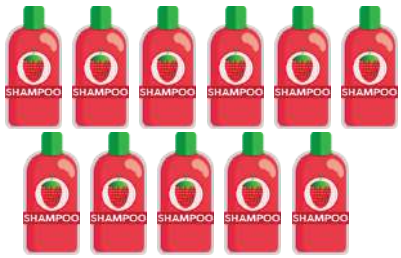

19

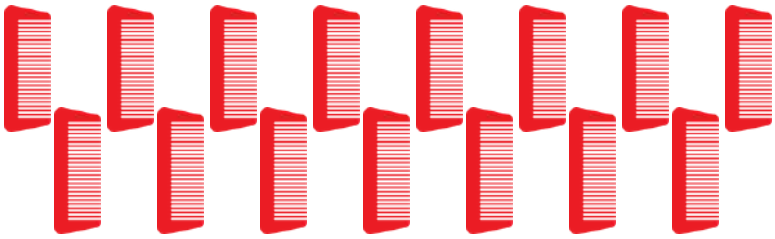

20

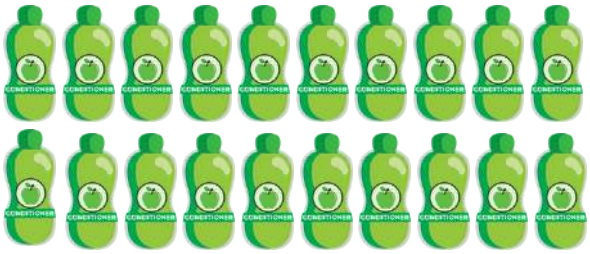

11

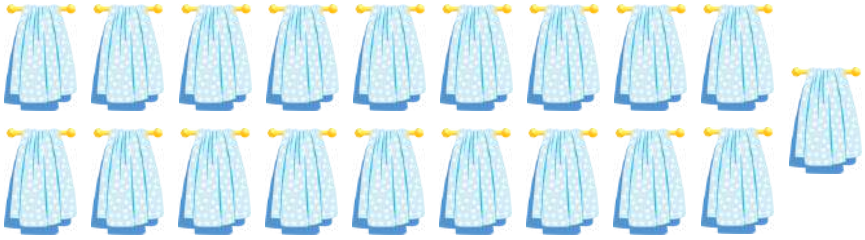

18

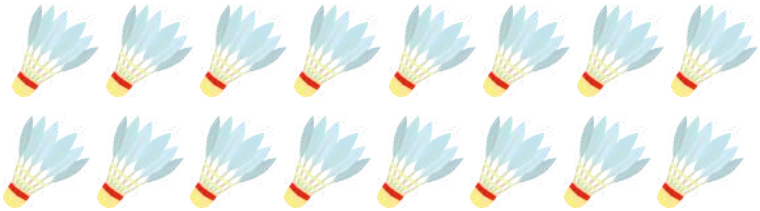

15

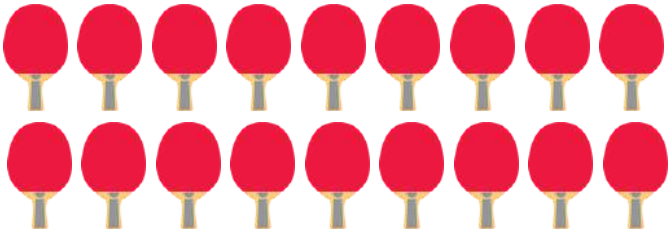

16

Count and Match Worksheets

Name:

Class:

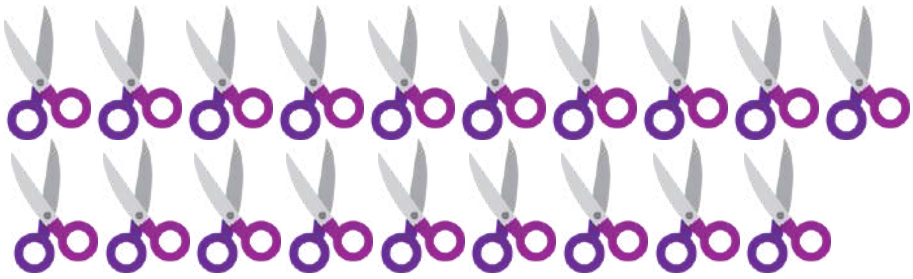

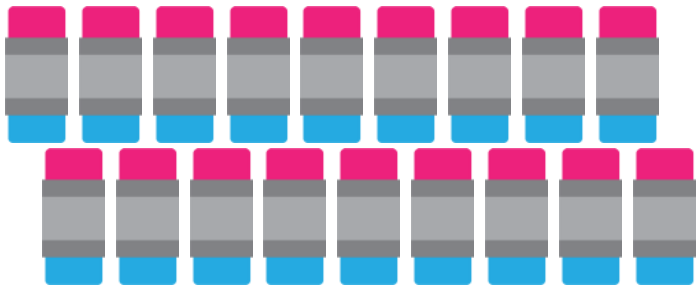

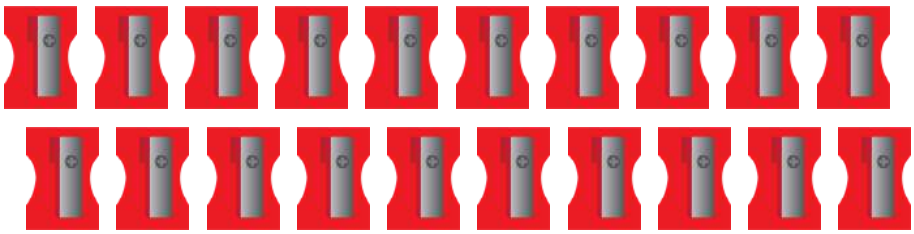

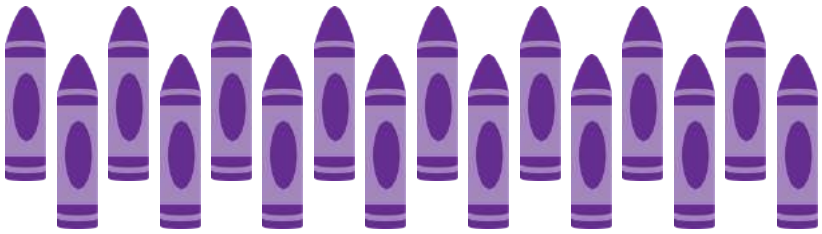

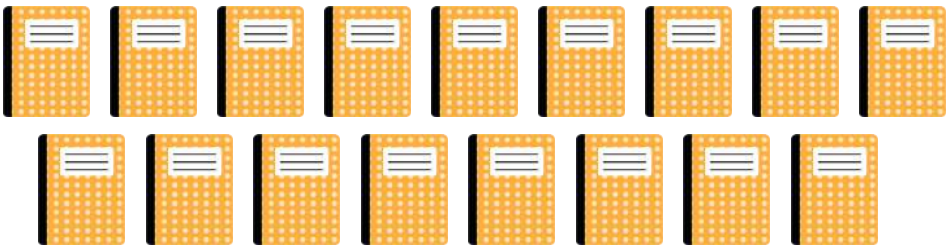

Count the number of each item and write the number in the box.

Count and Match Worksheets

Name:

Class:

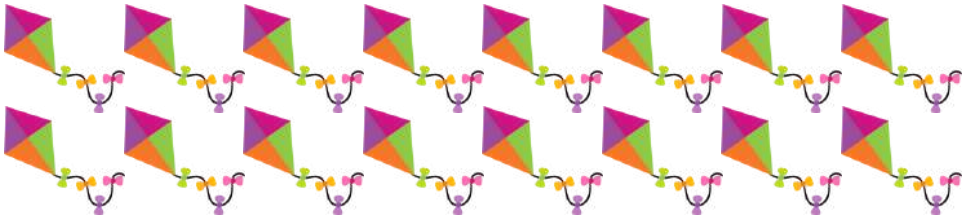

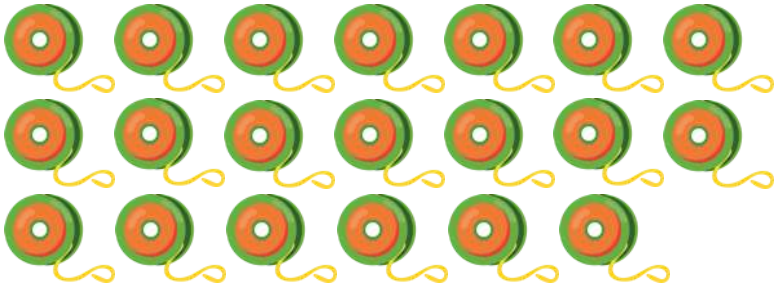

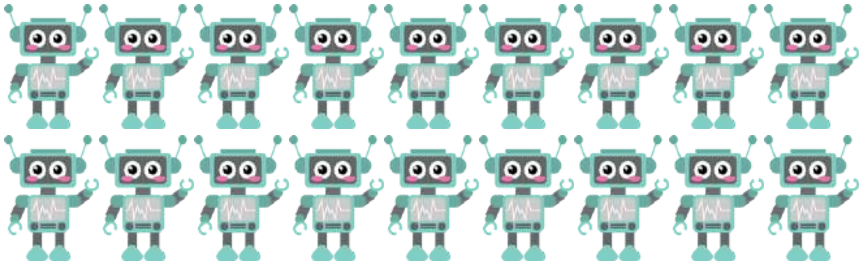

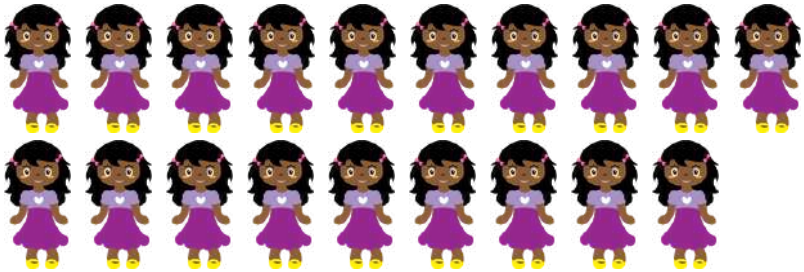

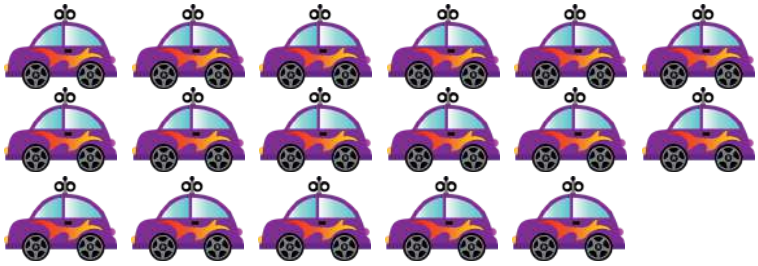

Count the number of each item and write the number in the box.

Count and Match Worksheets

Name:

Class:

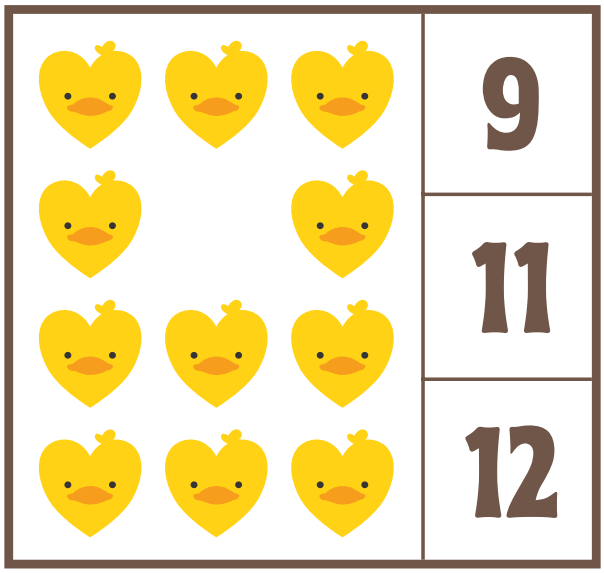

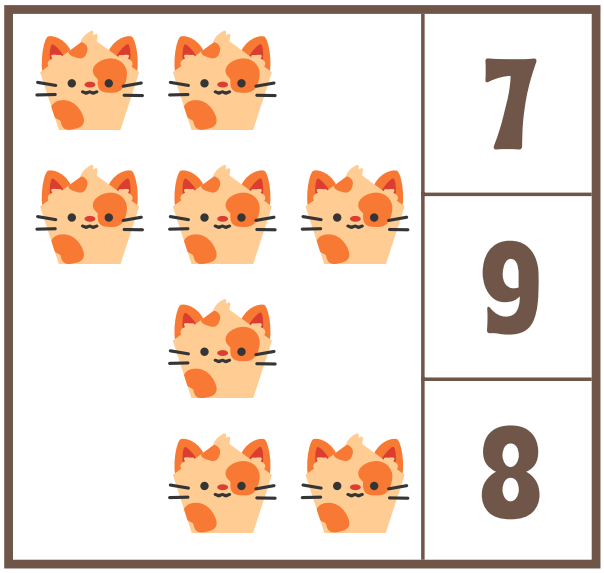

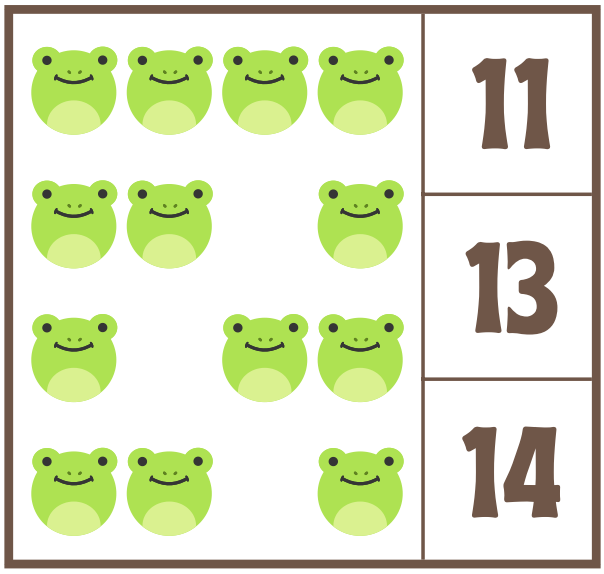

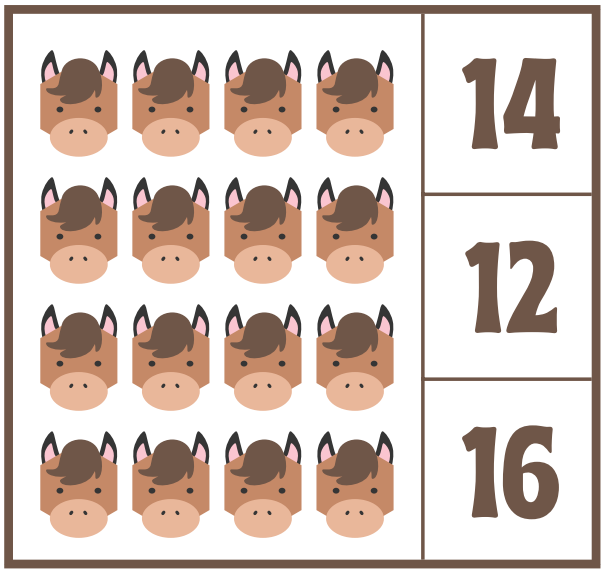

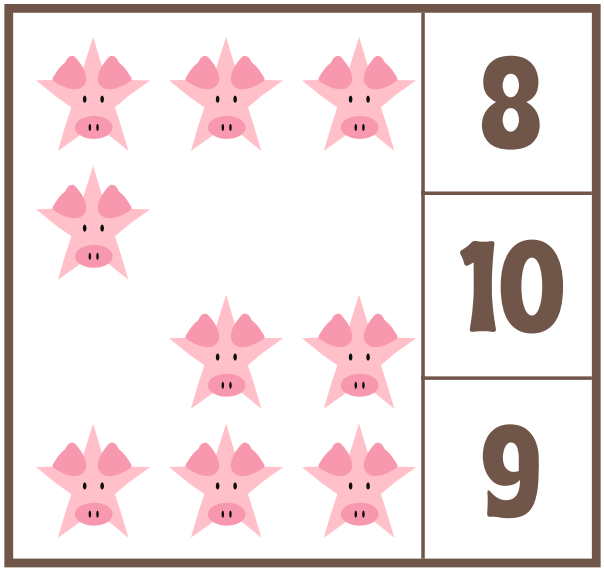

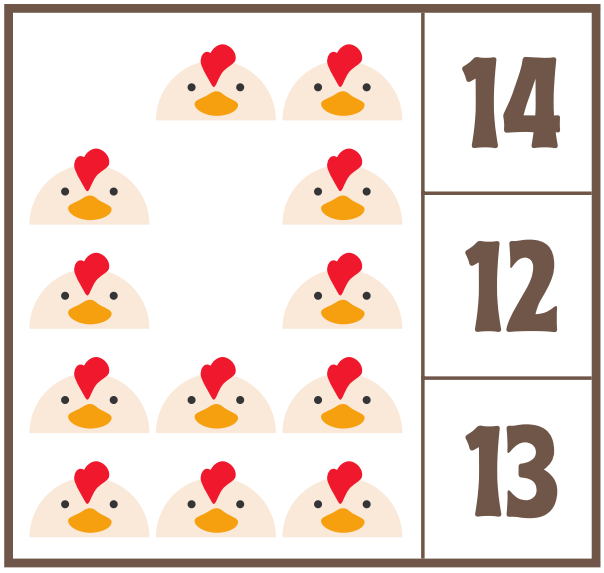

Count objects and color or circle them by matching the correct number.

Count and Match Worksheets

Name:

Class:

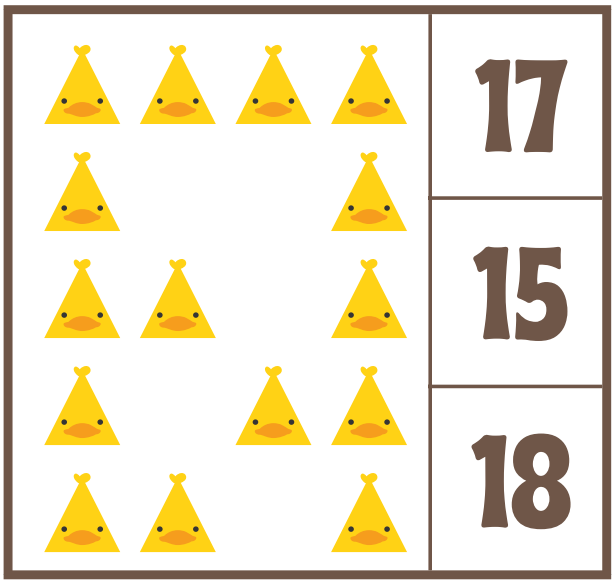

Count objects and color or circle them by matching the correct number.

17

15

18

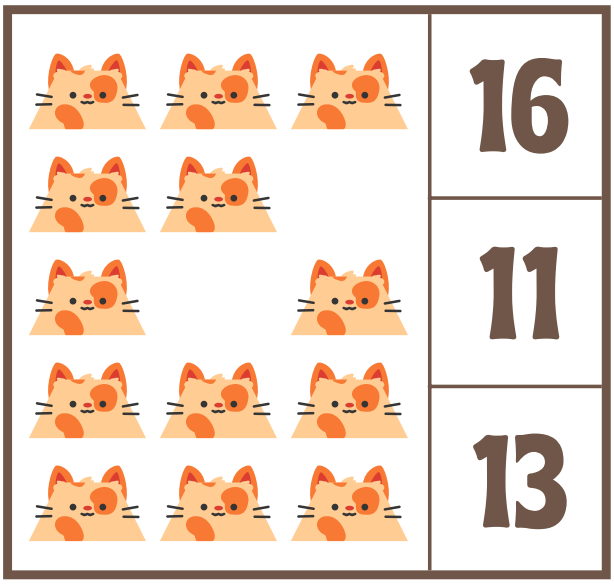

16

11

13

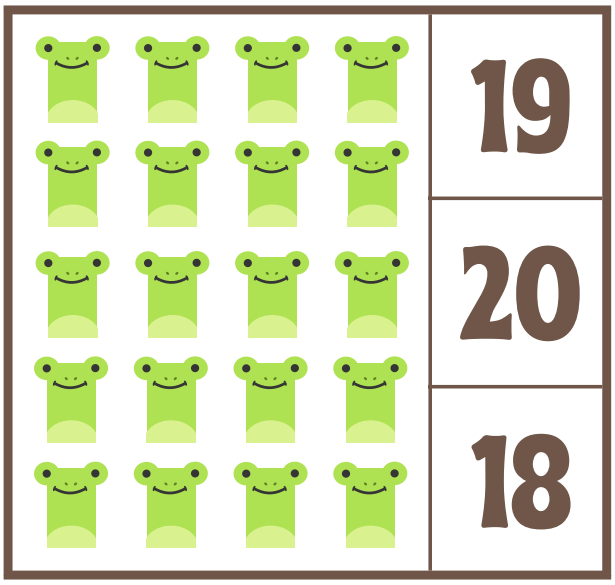

19

20

18

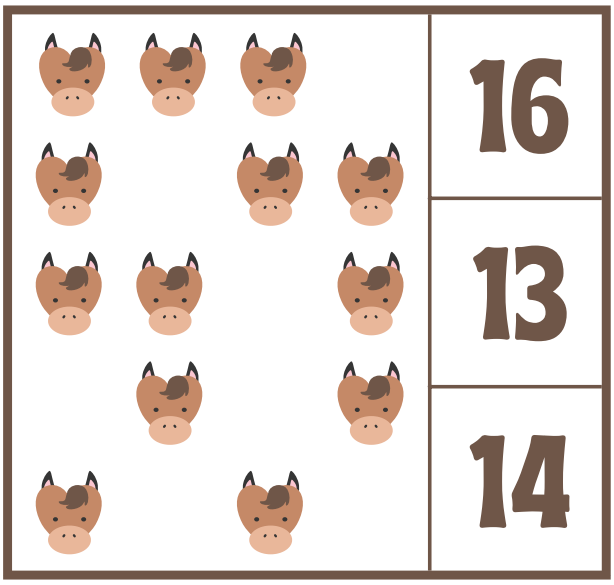

16

13

14

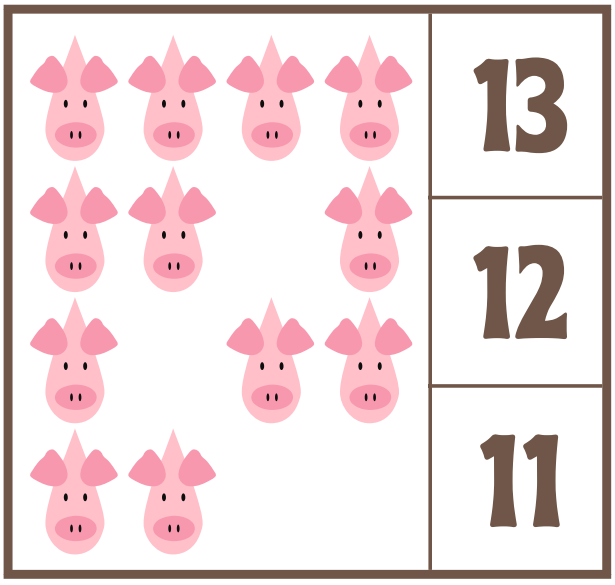

13

12

11

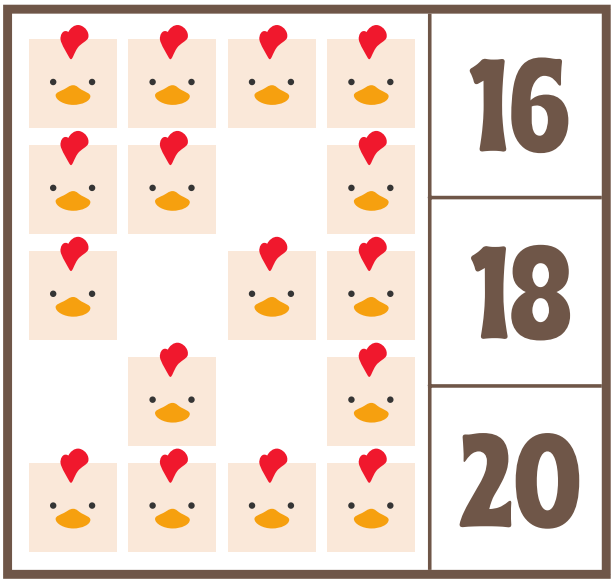

16

18

20

Count and Match Worksheets

Name:

Class:

Count and add shapes, match the exact number.

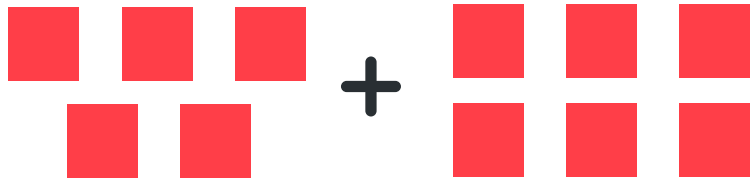

14

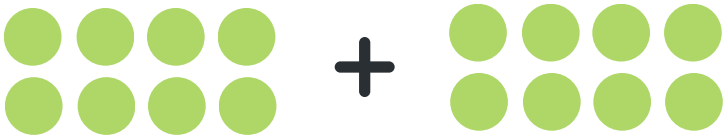

15

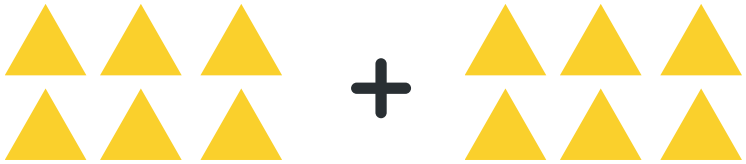

17

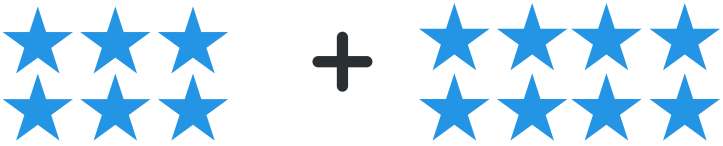

11

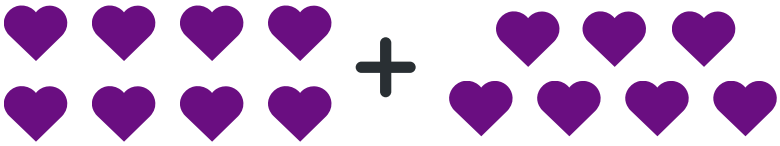

16

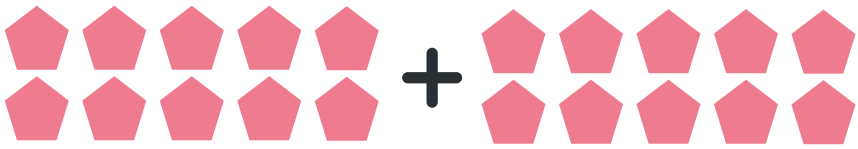

12

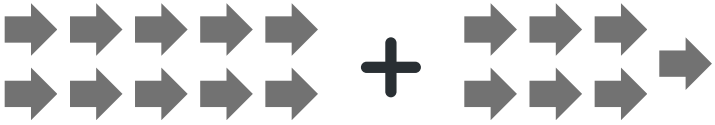

20

Count and Match Worksheets

Name:

Class:

Count and add objects, match the exact number.

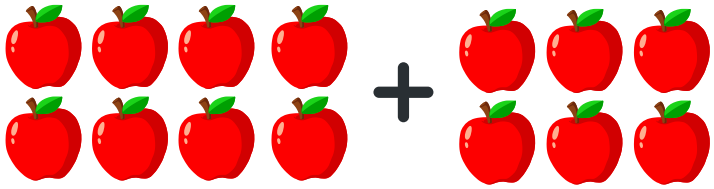

20

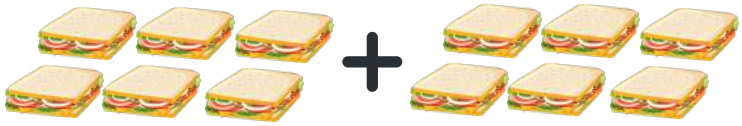

16

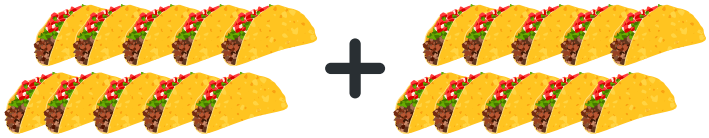

12

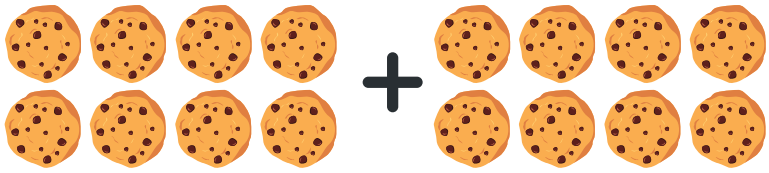

14

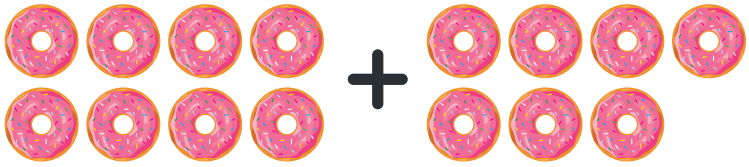

11

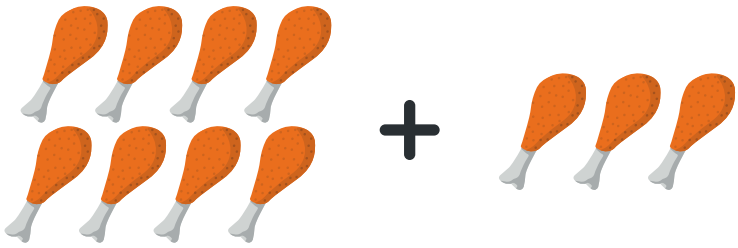

14

A to Z WORKSHEET

Count and Match Worksheets

Name:

Class:

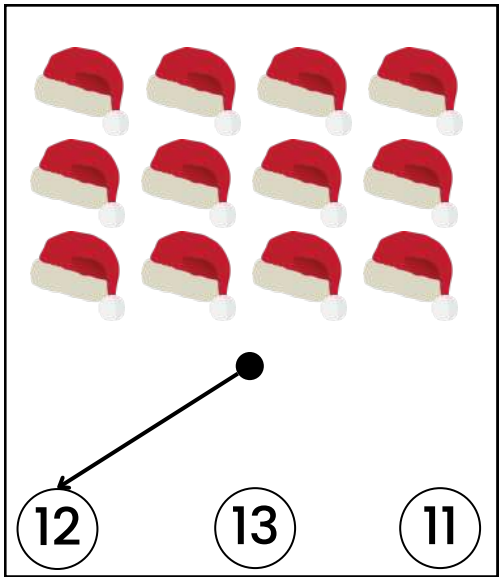

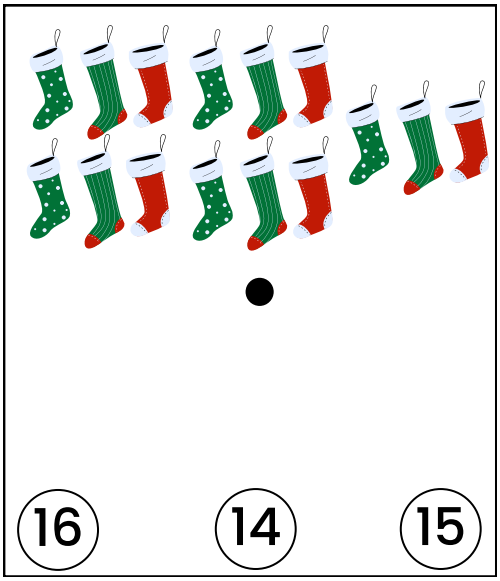

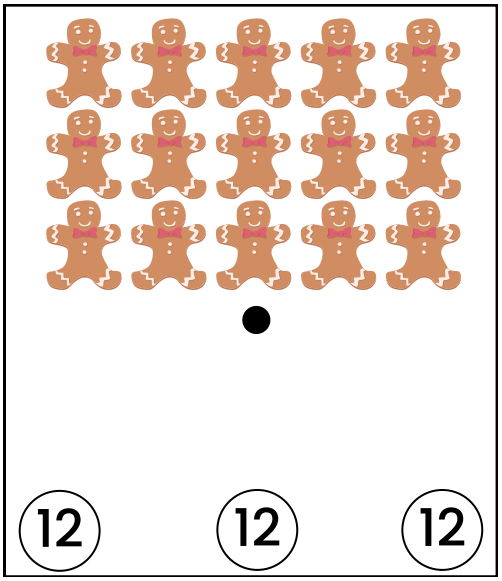

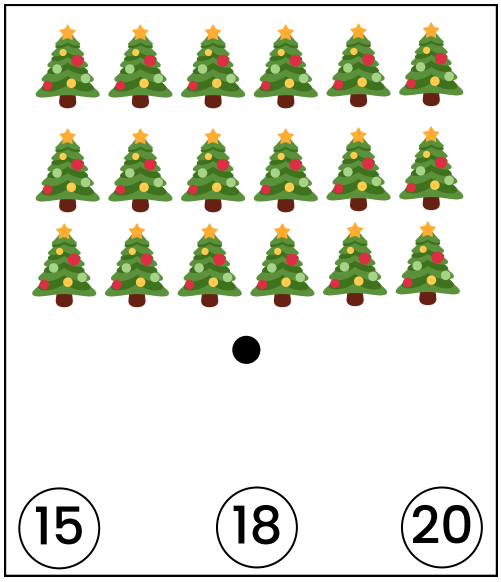

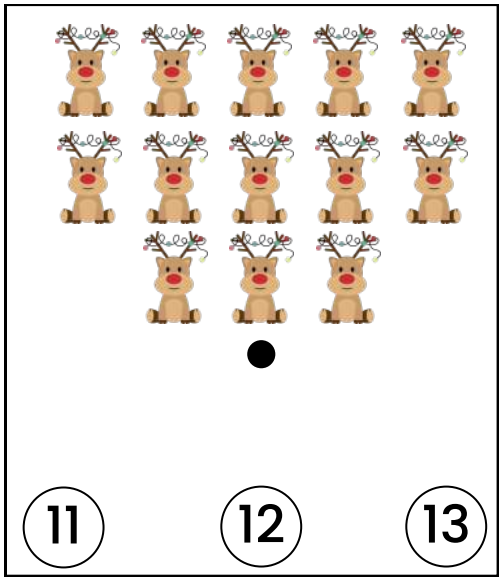

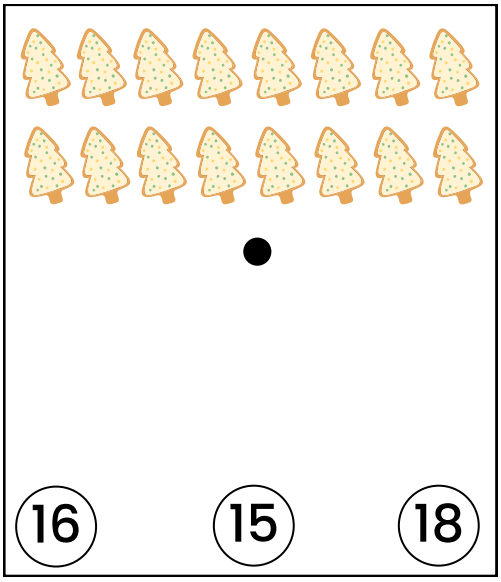

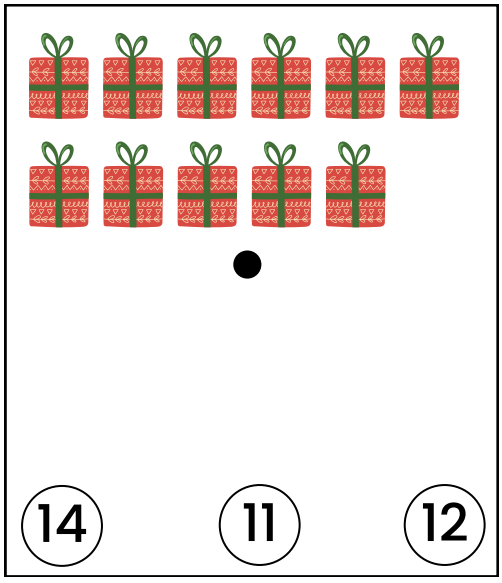

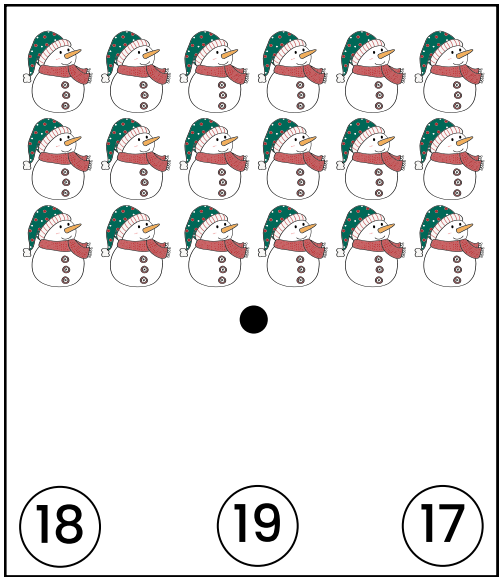

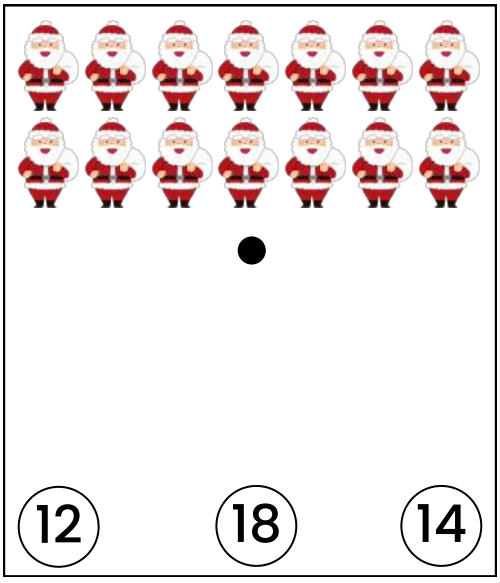

Count each set of objects and match with the correct number.